Task

1.4

Name _____ Date: _____

Course: US History/Ms. Brown **Homeroom:**

7th Grade US History
Standard #7H102; 7H103 – Do Now – Day #6

Aims: SWBAT define and use essential geographic vocabulary such as hemisphere, equator, longitude, latitude and prime meridian
SWBAT locate and label (with correct spelling) the 7 continents and 5 oceans on a map

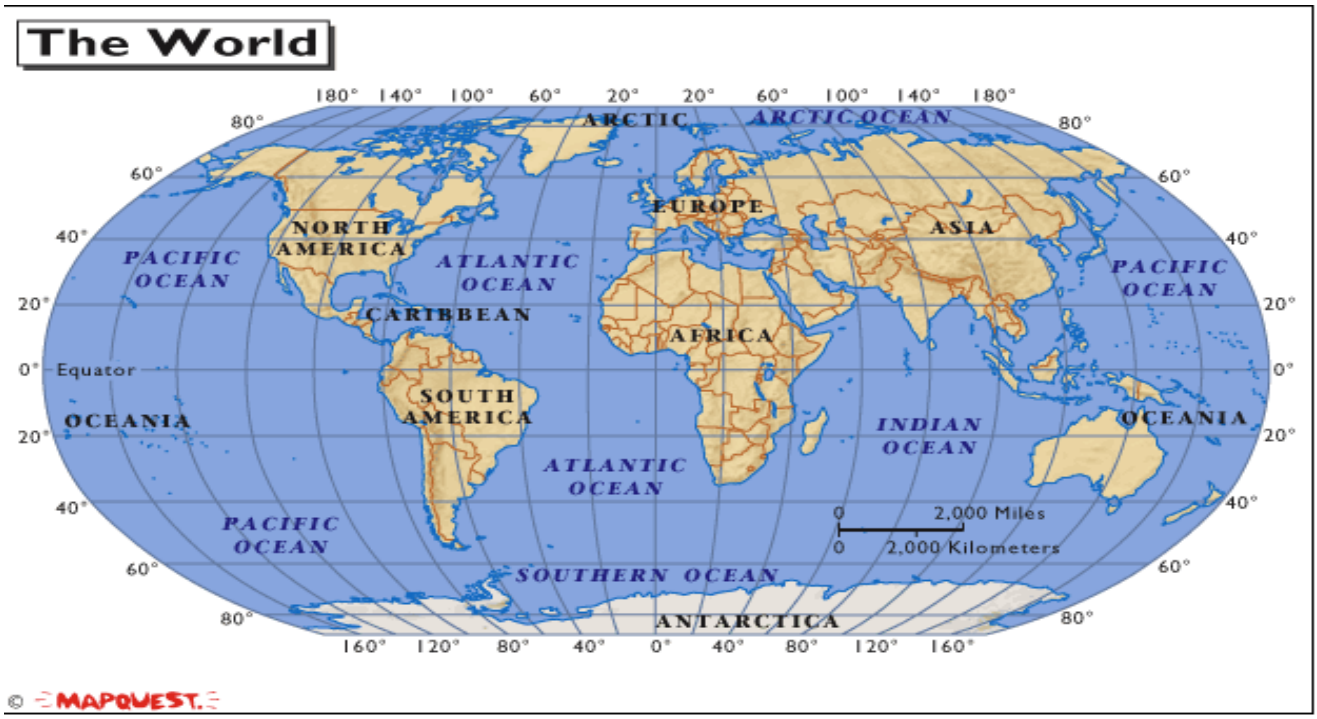

Directions: What do you think of when you see a map of the world? Answer the question below in complete sentences or bullets.

DO NOW

I See...	I Think...	I Wonder...

Need Help? **Email:** abrown@democracyprep.org or **Call** 646.477.2663

I. Continents and Oceans

My Classmates See	My Classmates Think…	My Classmates Wonder…

The Earth is made up of _____ and _____.

The seven continents are:

1. _____
2. _____
3. _____
4. _____
5. _____
6. _____
7. _____

The five oceans are:

1. _____
2. _____
3. _____
4. _____
5. _____

II.

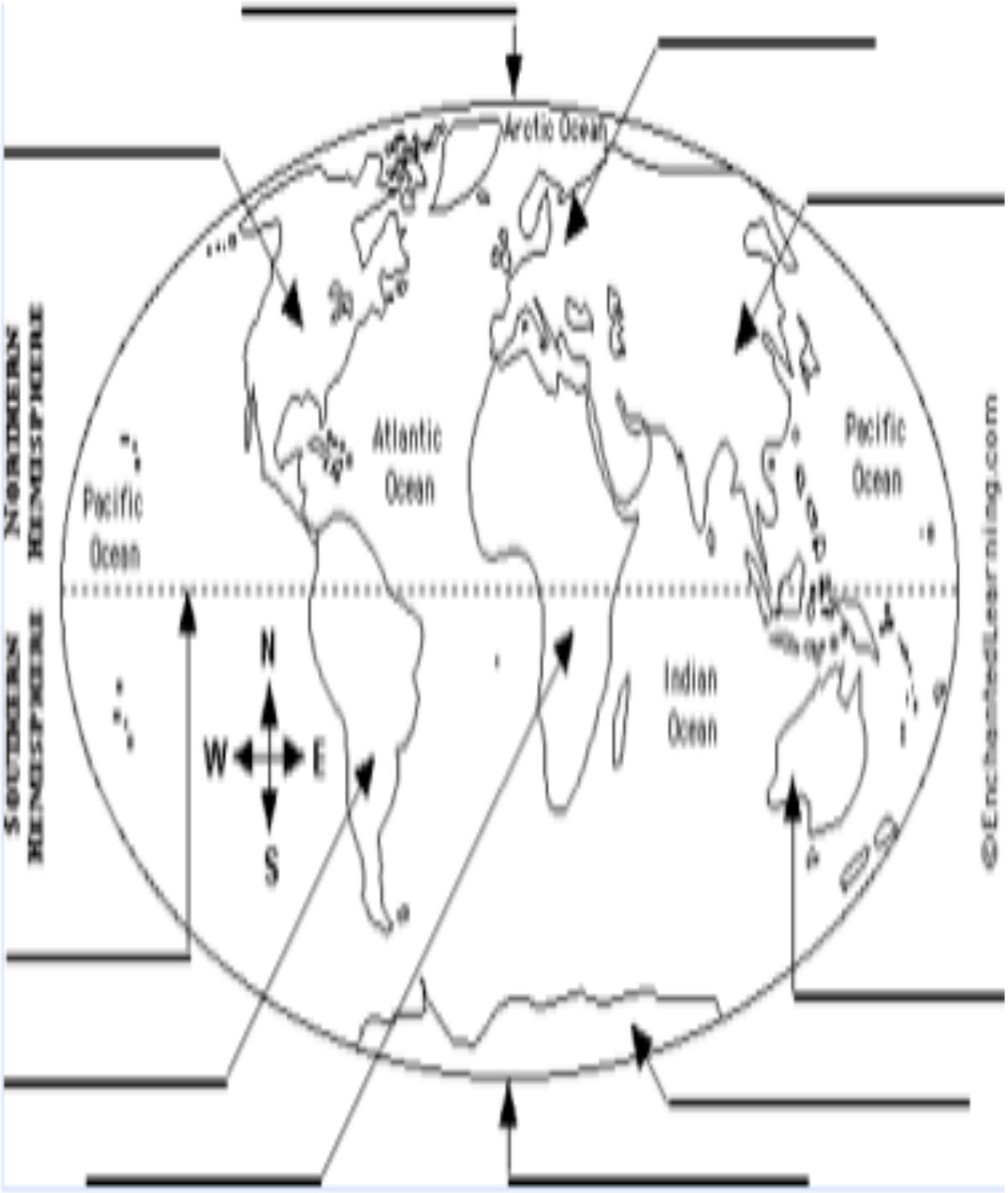

MAP MINUTE!

Directions: You have one minute label the 7 continents in PENCIL and circle the 4oceans with your PEN. You will see that were are more than 7 lines on the map, don't let the extra lines fool you! BRAINAIC CHALLENGE: Write in the missing fifth ocean

Task 1.4

Name _____ Date: _____ Homeroom: _____

Name _____ Date: _____ Homeroom: _____

III. Hemispheres and Special Lines of Latitude and Longitude

What is a Hemisphere?

The word _____ means _____ of a _____. A _____ is half of the Earth's surface. There are _____ hemispheres: _____, _____, _____, and _____.

How is the World divided into hemispheres?

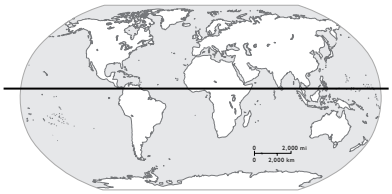

The _____ is the line of _____ that divides the World into the _____ and _____ hemispheres. The _____ is located at _____.

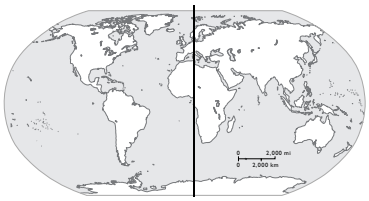

The _____ is the line of _____that divides the World into the _____ and _____ hemispheres. The _____ is located at _____.

What are other important lines of latitude?

The Tropics:

The _____ is the line of latitude that is _____ degrees _____ of the equator

The _____ is the line of latitude that is _____ degrees _____ of the equator

Task

1.4

Name _____ Date: _____ Homeroom: _____

The Circles:

The _____ is the line of latitude located at _____ _____ degrees _____ of the equator

The _____ is the line of latitude located at _____ degrees _____ of the equator.

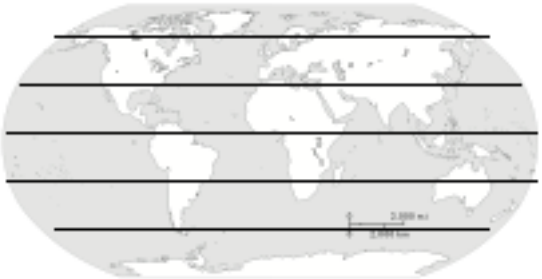

Why do we have latitude and longitude?

_____ and _____ work together to give an _____ location on the Earth.

Task

1.4

Name _____ Date: _____ Homeroom: _____

Let's Practice!

Directions: In the boxes below write the definition of the terms and draw a picture of how that term should look.

Term	Definition	Picture
Equator		
Prime Meridian		
Tropic of Cancer		
Tropic of Capricorn		
Arctic Circle		
Antarctic Circle		

Task

1.4

Name _____ Date: _____ Homeroom: _____

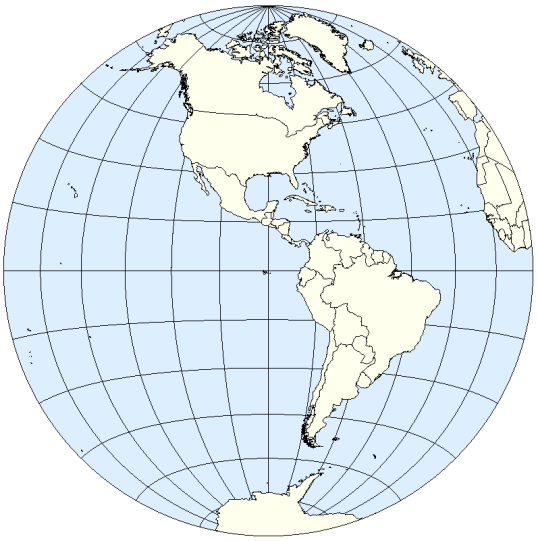

Continents located in the Western Hemisphere are:

- _____
- _____
- _____
- _____

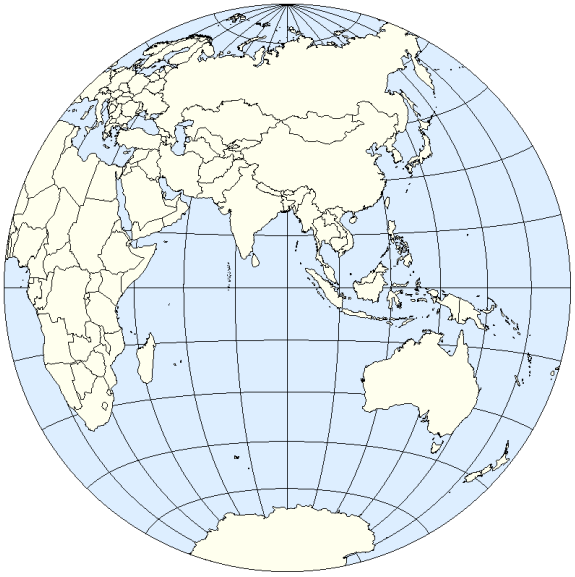

Continents located in the Eastern Hemisphere are:

- _____
- _____
- _____
- _____
- _____

*Antarctica is located in both the Eastern and Western Hemispheres

Task

1.4

Name _____ Date: _____ Homeroom: _____

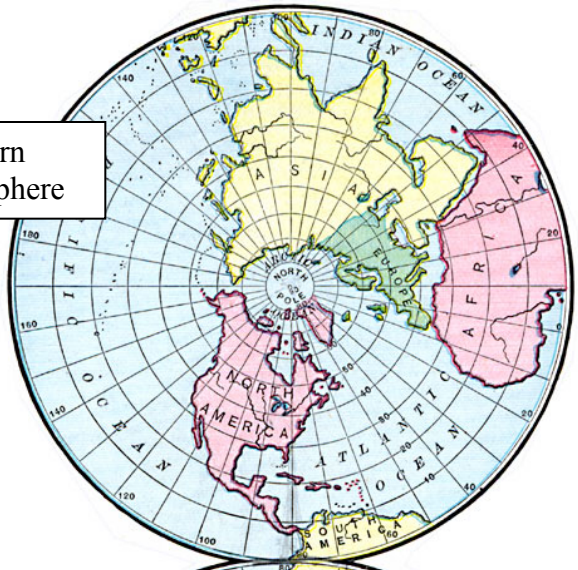

Northern Hemisphere

Continents located in the Northern Hemisphere are:

- _____
- _____
- _____
- _____
- _____

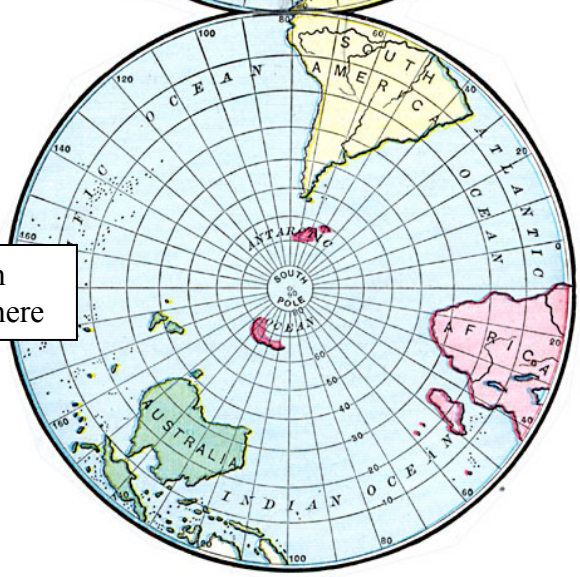

Southern Hemisphere

Continents located in the Southern Hemisphere are:

- _____
- _____
- _____
- _____

1. Which continents are located in both the Northern and the Southern Hemispheres?

_____

_____

2. Which continents are located in both the Eastern and the Western Hemispheres?

_____

_____

Task

1.4

Name _____ Date: _____ Homeroom: _____

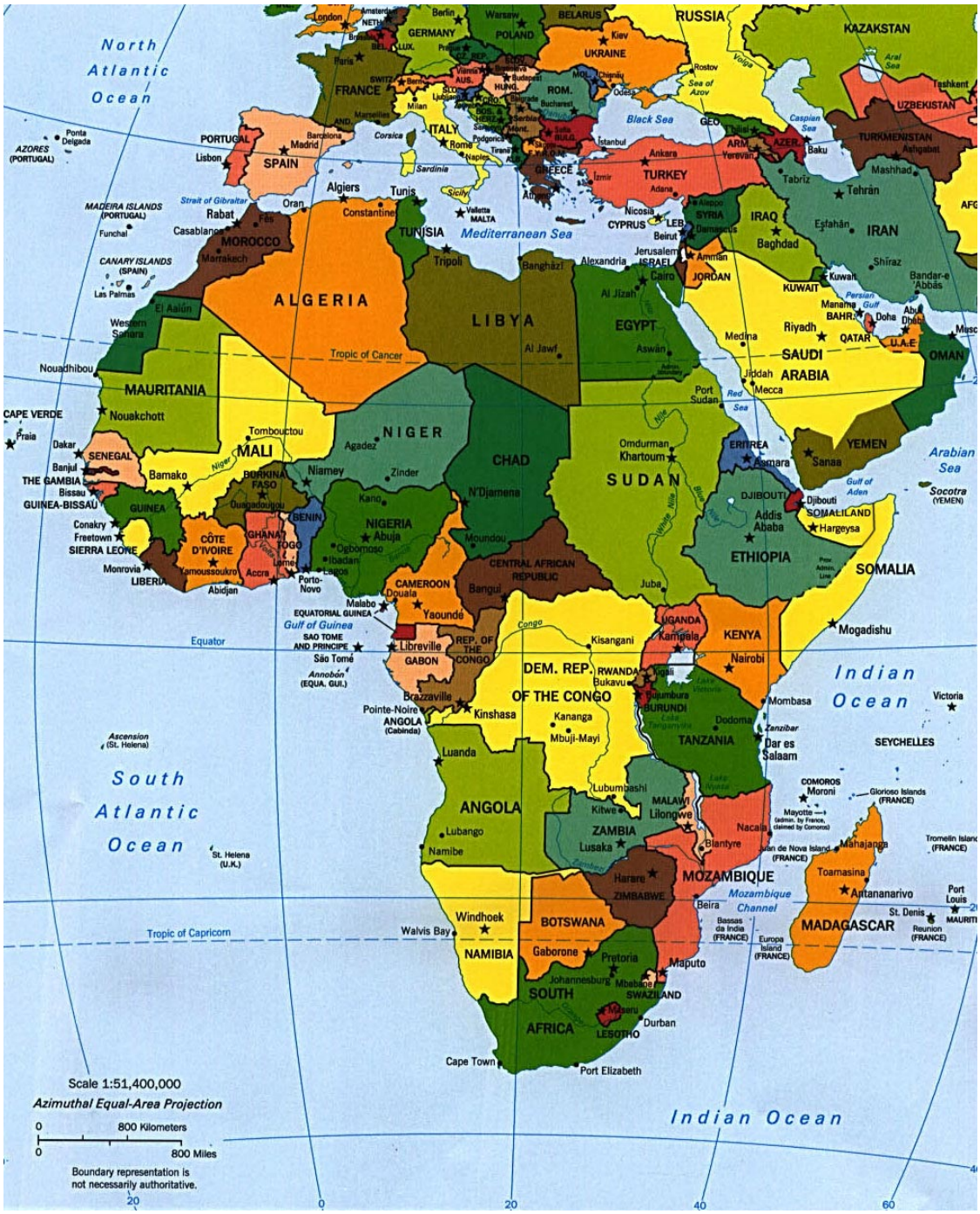

HOMEWORK

_____/10 Mastered/Passing/Not Mastered

Directions: Use the map to answer latitude and longitude questions. Your answers must be in complete sentences.

Need Help? **Email:** abrown@democracyprep.org or **Call** 646.477.2663

Task

1.4

Name _____ Date: _____ Homeroom: _____

1. Find the Equator and trace it across the map in red

2. Which Hemisphere(s) is Africa located in?

_____

_____

3. Which African countries does the Equator run through?

_____

_____

_____

4. Which African country is the furthest South?

_____

_____

5. Which two oceans border the African continent?

_____

_____

Task

1.4

Name _____ Date: _____ Homeroom: _____

EXIT TICKET

_____/5 Mastered/Passing/Not Mastered

1. True or False: The United States is located in the Eastern Hemisphere?
   a. True
   b. False

2. Which invisible line separates the Northern Hemisphere from the Southern Hemisphere?
   a. The Tropic of Cancer
   b. The Prime Meridian
   c. The Equator
   d. The Arctic Circle

3. Which invisible line separates the Eastern Hemisphere from the Western Hemisphere?
   a. The Antarctic Circle
   b. The Tropic of Capricorn
   c. The Equator
   d. The Prime Meridian

4. Which direction do lines of latitude run? (use cardinal directions) _____ to _____

5. Which direction do lines of longitude run? (use cardinal directions) _____ to _____